Name _____

Skill: Learning Minutes

On each clock, draw where the minute hand should go.

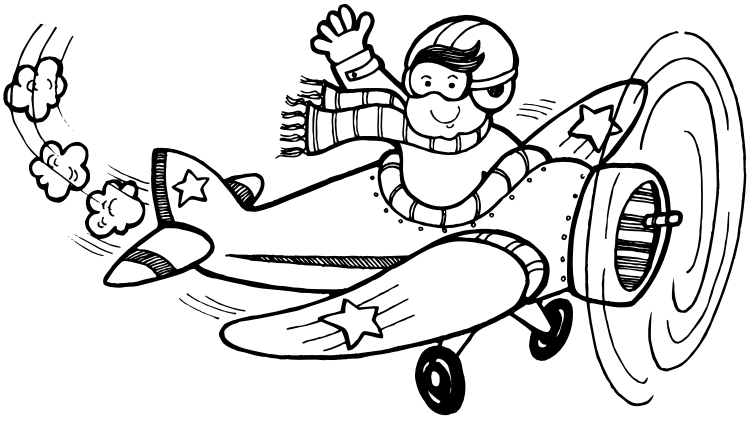

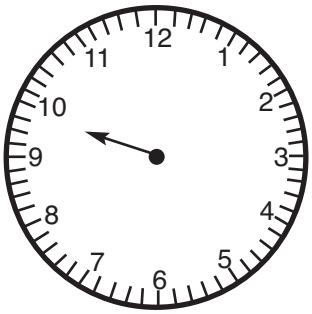 **9:54**	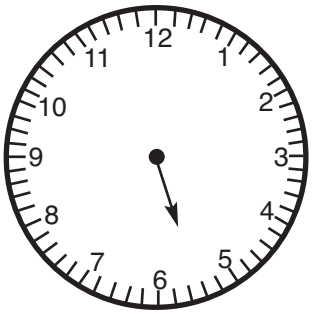 **5:36**	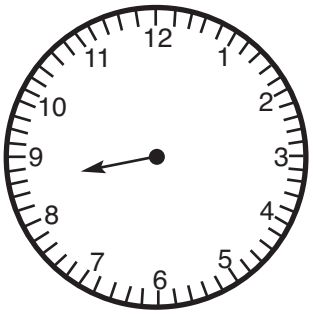 **8:57**
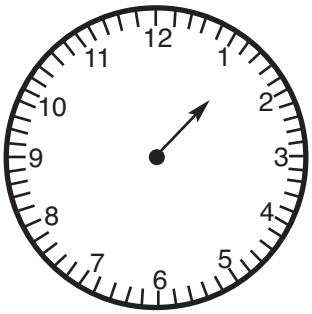 **1:13**	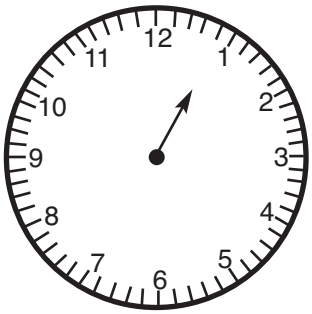 **12:49**	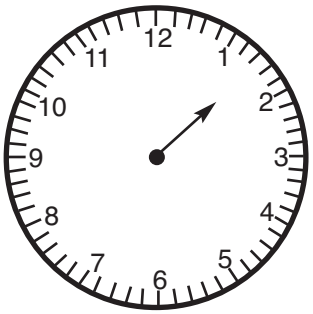 **2:27**
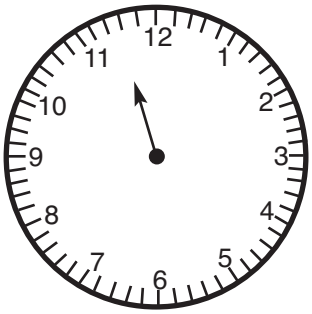 **11:38**	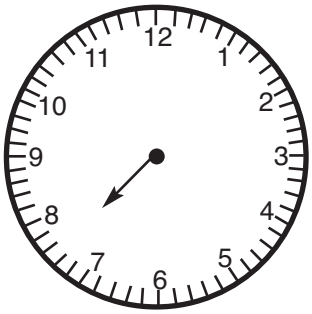 **7:41**	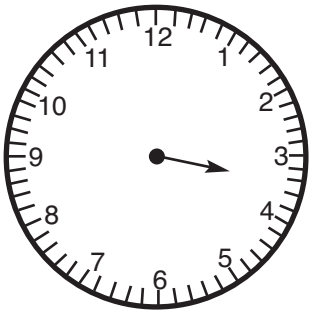 **3:22**

© Teacher's Friend, a Scholastic Company

Answer Key

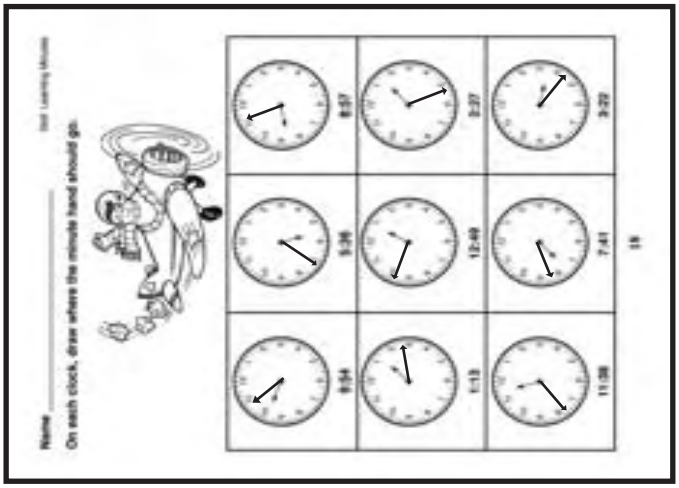

Page 18

© Teacher's Friend, a Scholastic Company