Shapes on a Snake

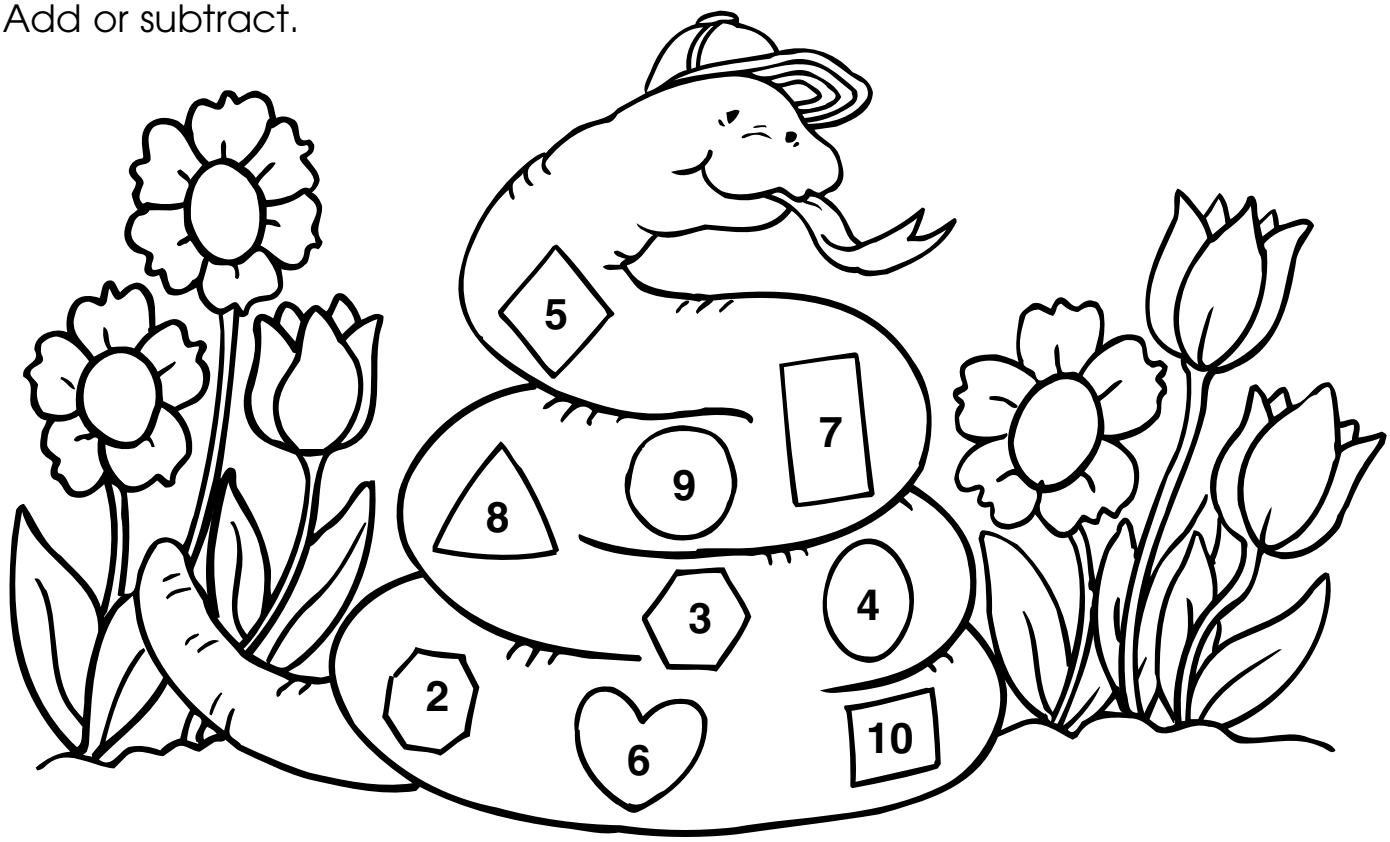

Add or subtract.

A. 6 + 4 = 10

B. ▭ – ◇ = _____

C. ○ – ⬡ = _____

D. ⬮ + ♡ = _____

E. ▯ + ⬡ = _____

F. ⬡ + ⬡ = _____

G. ◇ + ⬡ = _____

H. ♡ + ⬮ = _____

I. △ – ▯ = _____

J. ▭ – ⬡ = _____

Scholastic Teaching Resources *Get Ready for 2nd Grade*