Apples and Cores

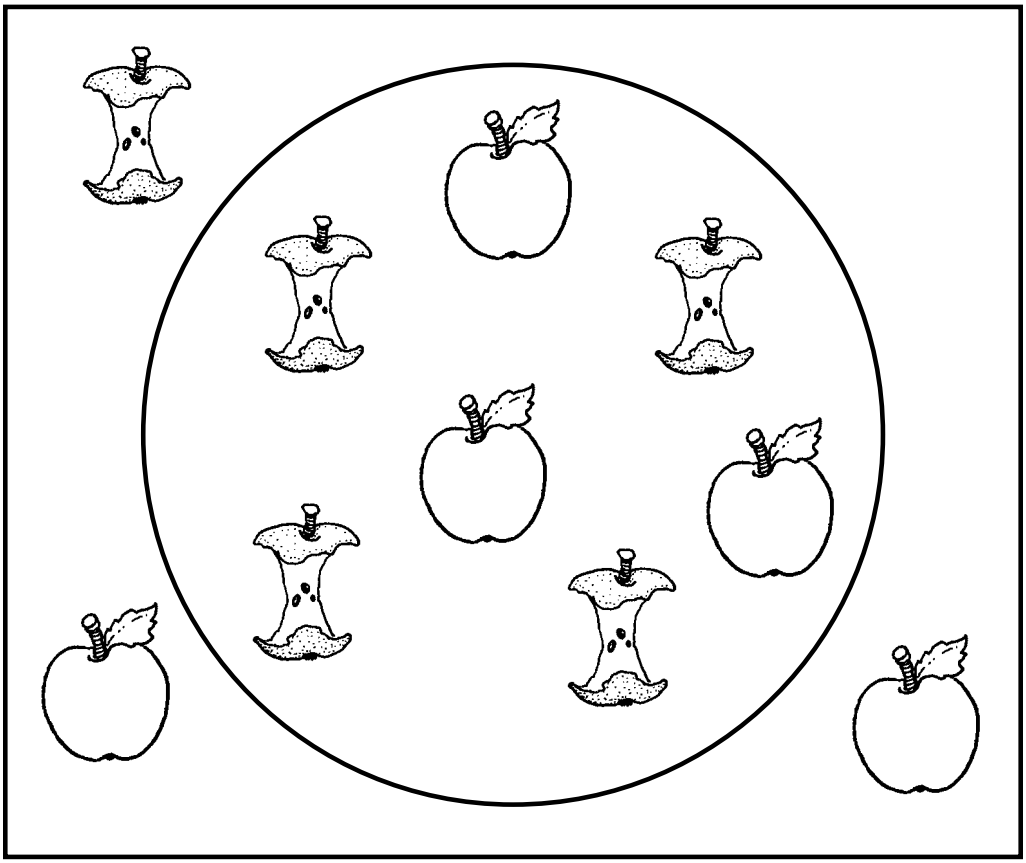

Use the information shown below to answer the questions.

1. How many 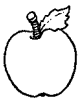 are in the circle? _____

2. How many 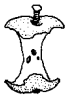 are in the circle? _____

3. How many 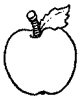 are not in the circle? _____

4. How many 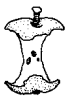 are not in the circle? _____

5. How many 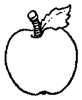 are there in all? _____

6. How many 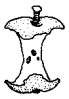 are there in all? _____

Scholastic Teaching Resources *Get Ready for 1st Grade*